Escola: _____ Diretora: _____

Disciplina: _____ Professora: _____ Turma: _____

Aluno: _____ Data: _____

Polígonos

Escreva o nome do Polígono e a quantidade de lados que possui.

Polígono	Nome	Nº de Lados
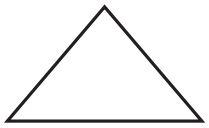	_____	_____
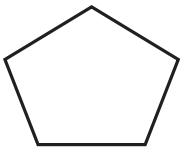	_____	_____
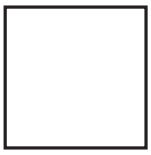	_____	_____
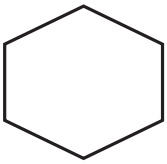	_____	_____
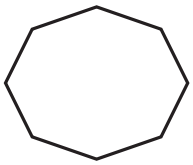	_____	_____
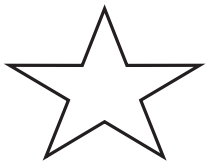	_____	_____
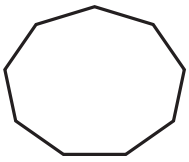	_____	_____
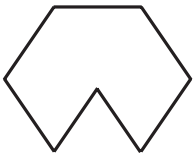	_____	_____

BRWORKS BRASIL © 2018 CNPJ 14.835.927.0001.56 . AULA PRONTA - www.aulapronta.com.br - Todos os direitos reservados . Expressamente proibidos: a cópia, reprodução, difusão, transmissão, modificação, venda, publicação, distribuição ou qualquer outro uso além do pessoal.